Please do not print me!

Remember to print from page 2 to avoid wasting paper and ink.

Year 1 Maths Number Place and Value Workbook - Answers

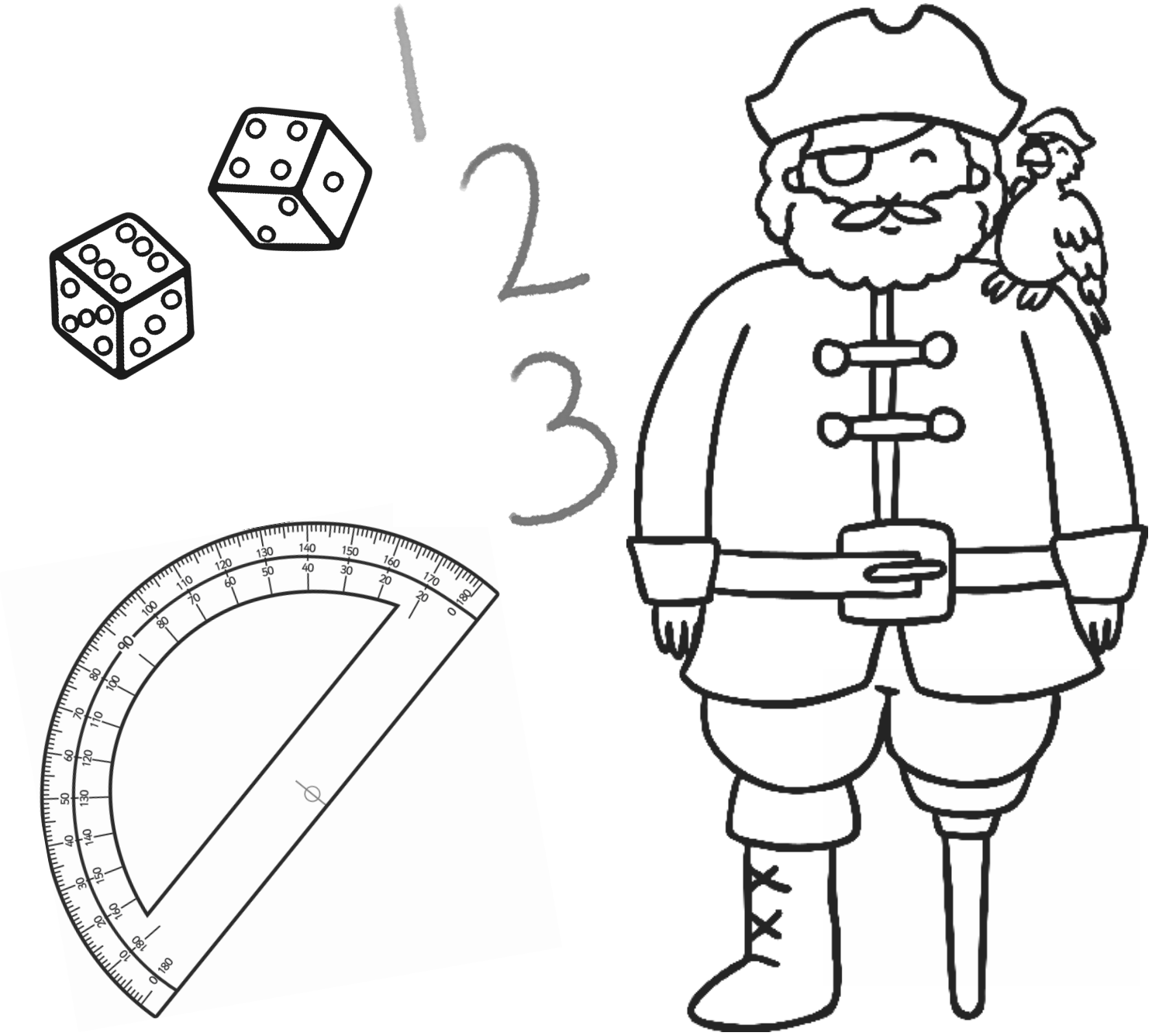

REGENT STUDIES
Focused education on life's walk!
www.regentstudies.com

Year 1 Maths Number Place and Value Workbook - Answers

Year 1 Programme of Study – Number and Place Value

Statutory Requirements	Worksheet	Page Number	Notes
Count to and across 100, forwards and backwards, beginning with 0 or 1, or from any given number	Counting to and across 100 from any given number	3	
Count, read and write numbers to 100 in numerals; count in multiples of twos, fives and tens	Number Writing Worksheets Addition worksheets – counting in 2s, 5s and 10s	4 - 29	
Given a number, identify one more and one less	Number Writing Worksheets One More One Less Number Writing Activity Sheet Lorry	4 - 23 27	
Identify and represent numbers using objects and pictorial representations including the number line, and use the language of: equal to, more than, less than (fewer), most, least	Fill in the missing numbers on the number lines Using mathematical language	28 - 29	
Read and write numbers from 1 to 20 in numerals and words	Number Writing Worksheets	4 - 23	

Counting to and across 100 from Any Given Number Forwards and Backwards

1	2	3	4	5	6	7	8	9	10
11	12	13	14	15	16	17	18	19	20
21	22	23	24	25	26	27	28	29	30
31	32	33	34	35	36	37	38	39	40
41	42	43	44	45	46	47	48	49	50
51	52	53	54	55	56	57	58	59	60
61	62	63	64	65	66	67	68	69	70
71	72	73	74	75	76	77	78	79	80
81	82	83	84	85	86	87	88	89	90
91	92	93	94	95	96	97	98	99	100

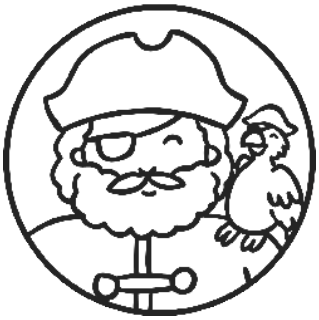

Can you complete the following sequences by counting on or counting back in 1s? Use the hundred square to help if you need to.

Forward:

1. 1, 2, 3, 4, 5, 6 , 7 , 8 , 9 , 10 ,
2. 11, 12, 13, 14, 15, 16 , 17 , 18 , 19 , 20 ,
3. 23, 24, 25, 26, 27, 28 , 29 , 30 , 31 , 32 ,
4. 41, 42, 43, 44, 45, 46 , 47 , 48 , 49 , 50 ,
5. 77, 78, 79, 80, 81, 82 , 83 , 84 , 85 , 86 ,
6. 92, 93, 94, 95, 96, 97 , 98 , 99 ,100 ,101 ,

Backwards:

1. 10, 9, 8, 7, 6, 5 , 4 , 3 , 2 , 1 ,
2. 17, 16, 15, 14, 13, 12 , 11 , 10 , 9 , 8 ,
3. 27, 26, 25, 24, 23, 22 , 21 , 20 , 19 , 18 ,
4. 39, 38, 37, 36, 35, 34 , 33 , 32 , 31 , 30 ,
5. 86, 85, 84, 83, 82, 81 , 80 , 79 , 78 , 77 ,
6. 107, 106, 105, 104, 103,102 ,101 ,100 , 99 , 98 ,

Challenge: Close your eyes and point your finger down on the hundred square. If you picked an even number count forwards. If you picked an odd number count backwards. See how far you can get in ten seconds!

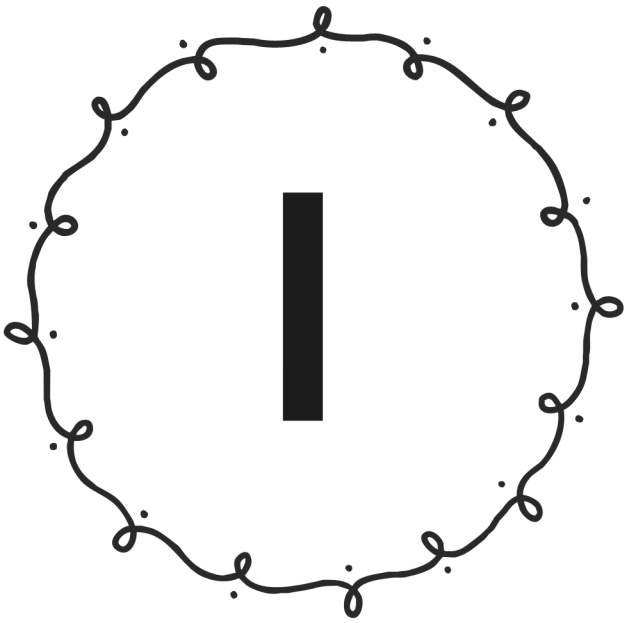

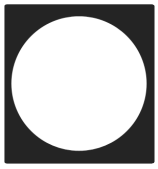

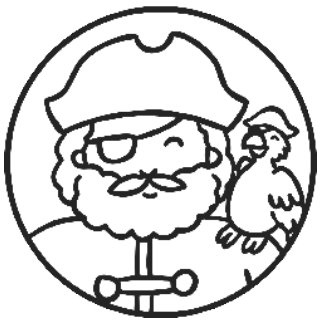

one

hundreds	tens	units
		1

2	0
one more +1	one less -1

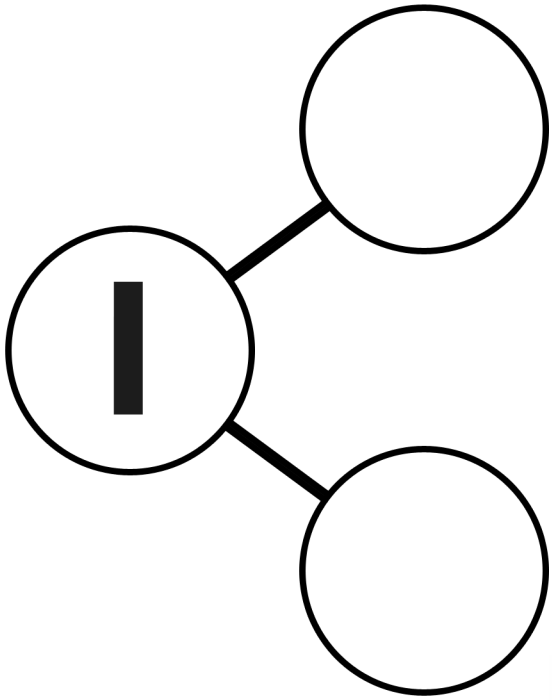

one

2

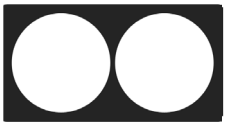

two

hundreds	tens	units
		2

3	1
one more +1	one less -1

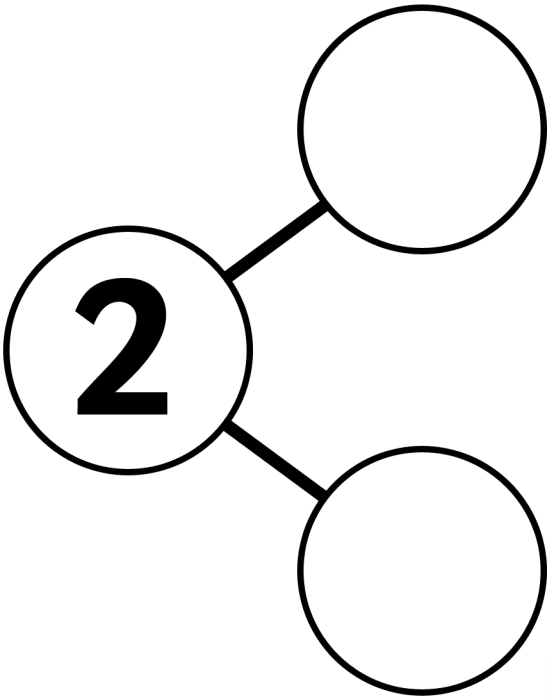

2 2 2 2 2

two

3

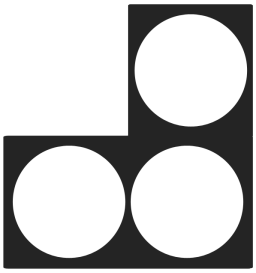

three

hundreds	tens	units
		3

4	2
one more +1	one less -1

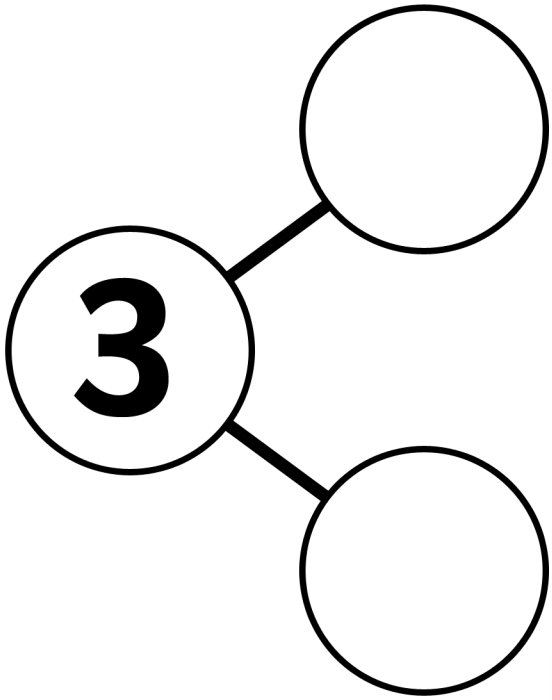

3 3 3 3 3

three

4

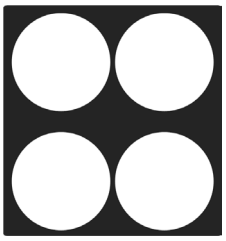

four

hundreds	tens	units
		4

5	3
one more +1	one less -1

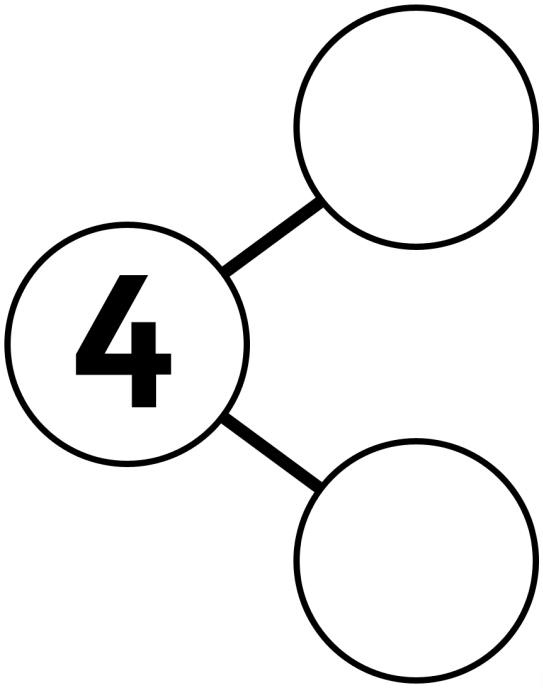

4 4 4 4 4

four

Number Writing Worksheets

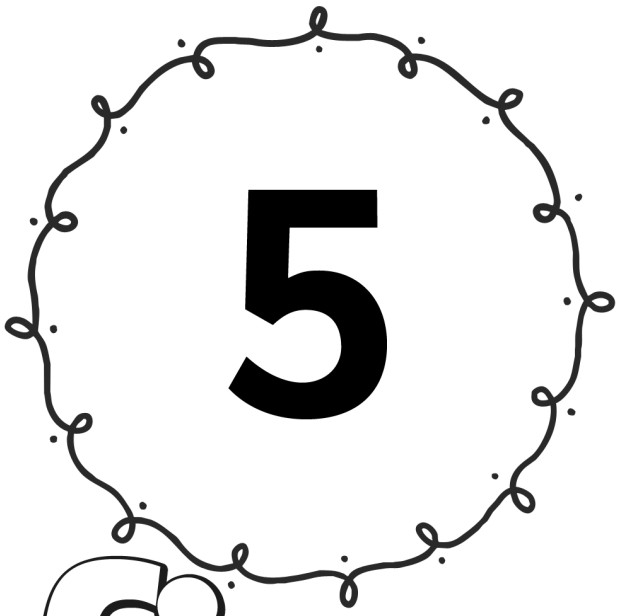

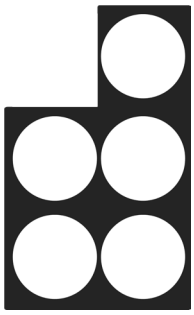

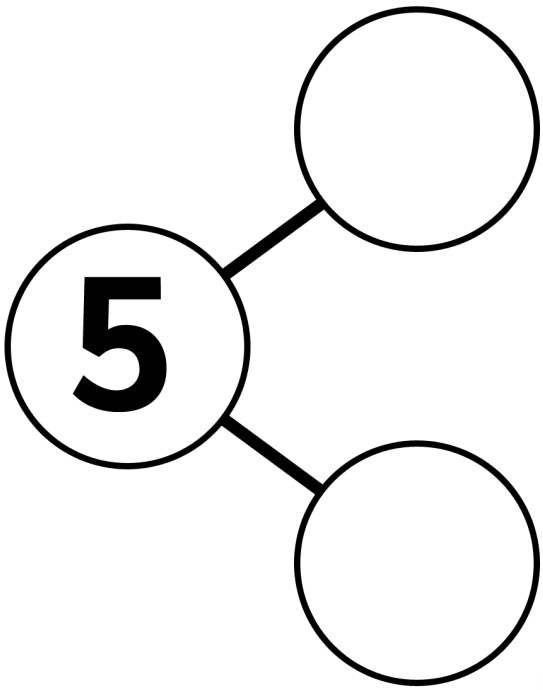

five

hundreds	tens	units
		5

6	4
one more +1	one less -1

5 5 5 5 5

five

REGENT STUDIES
Focused education on life's walk!
www.regentstudies.com

6

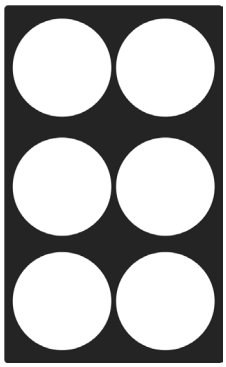

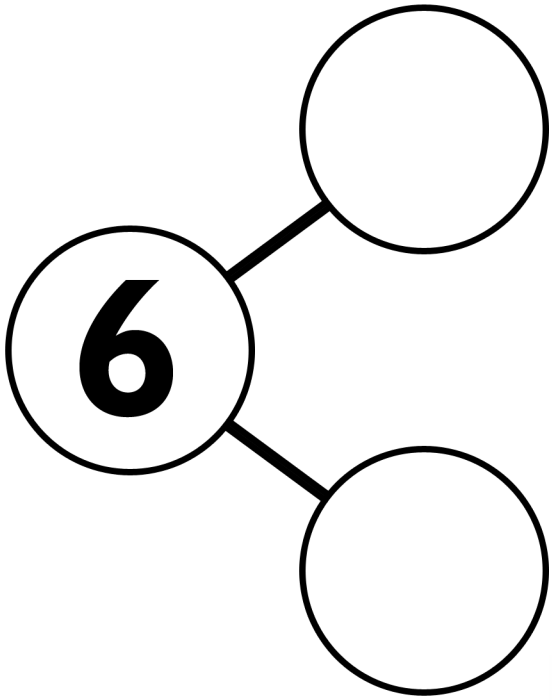

six

hundreds	tens	units
		6

7	5
one more +1	one less -1

6 6 6 6 6

six

7

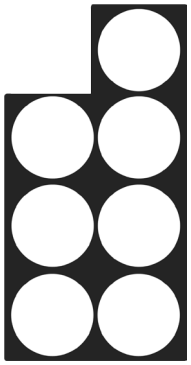

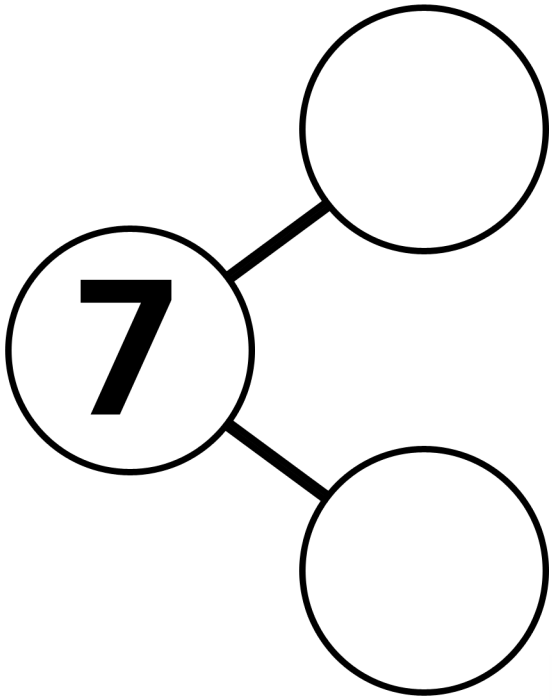

seven

hundreds	tens	units
		7

8	6
one more +1	one less -1

7 7 7 7 7

seven

8

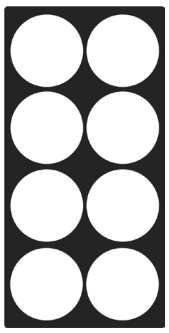

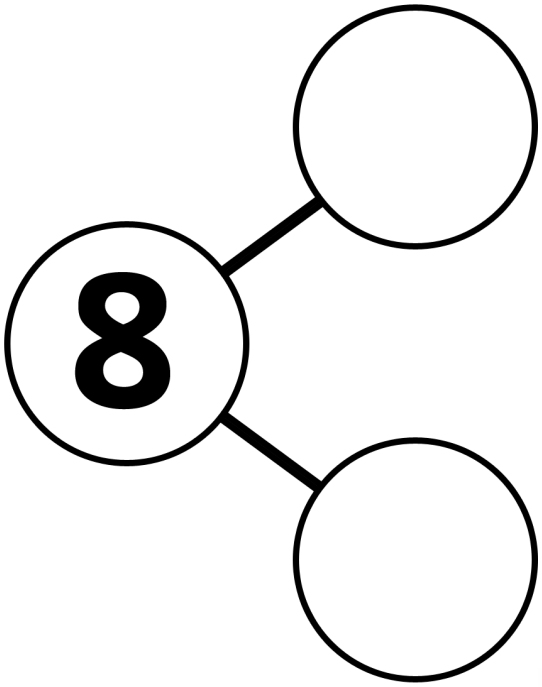

eight

hundreds	tens	units
		8

9	7
one more +1	one less -1

8 8 8 8 8

eight

9

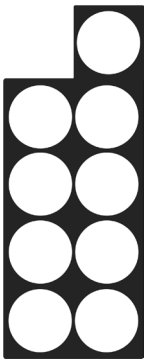

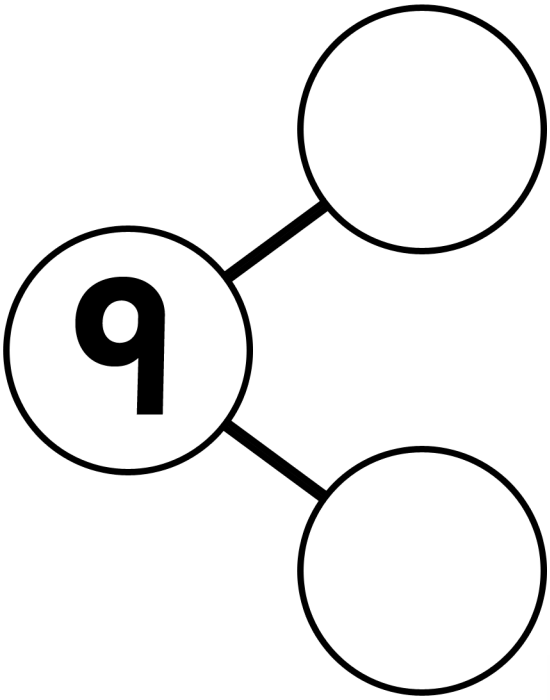

nine

hundreds	tens	units
		9

10	8
one more +1	one less -1

9 9 9 9 9

nine

10

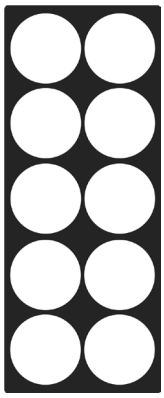

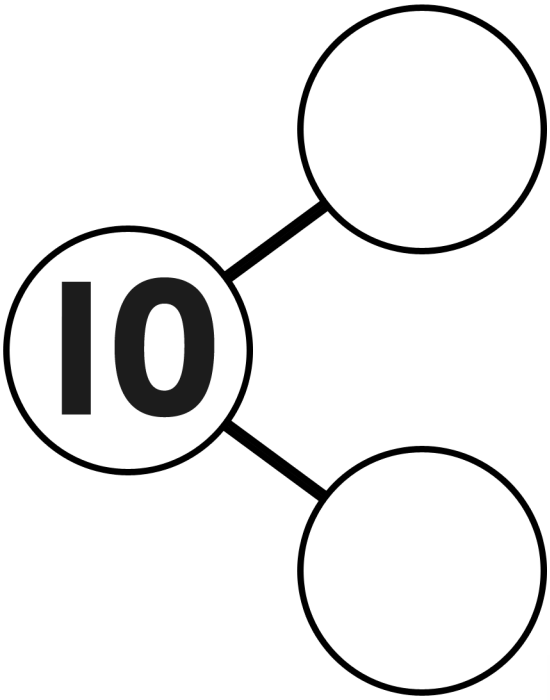

ten

hundreds	tens	units
	1	0

11	9
one more +1	one less -1

10 10 10

ten

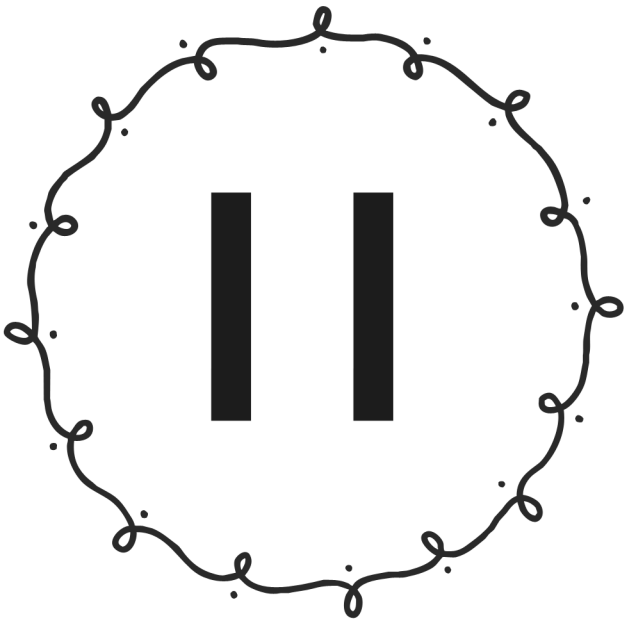

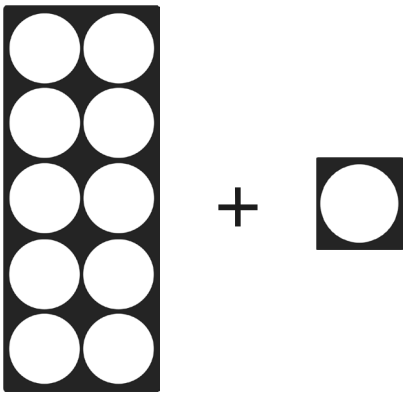

eleven

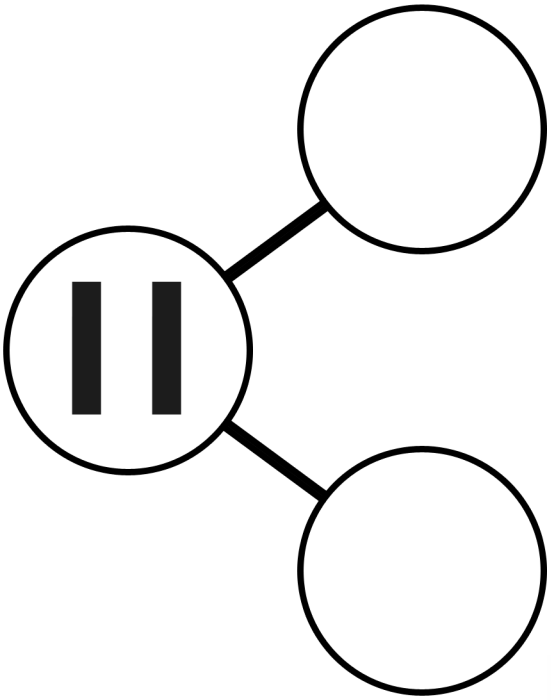

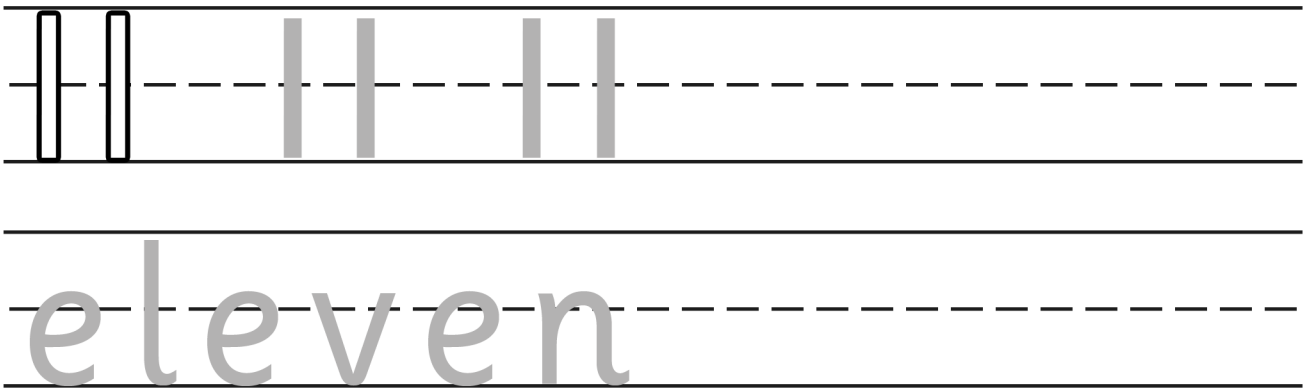

hundreds	tens	units
	1	1

12	10
one more +1	one less -1

REGENT STUDIES
Focused education on life's walk!
www.regentstudies.com

12

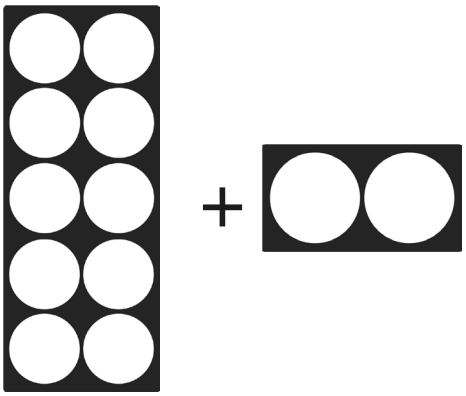

twelve

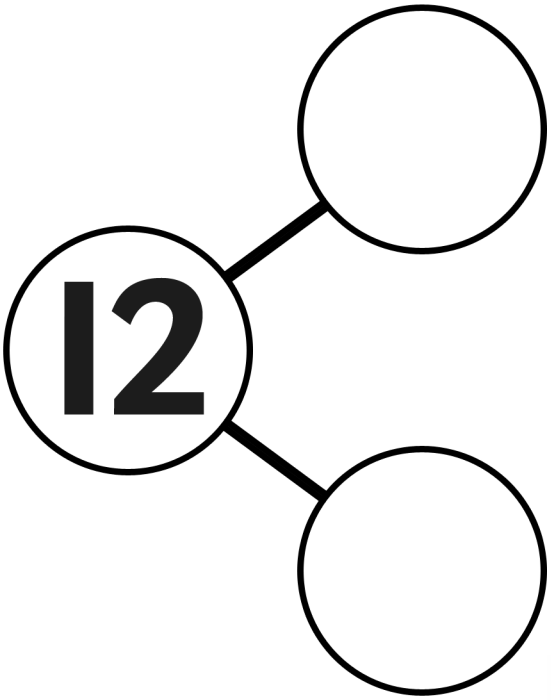

hundreds	tens	units
	1	2

13	11
one more +1	one less -1

12 12 12

twelve

13

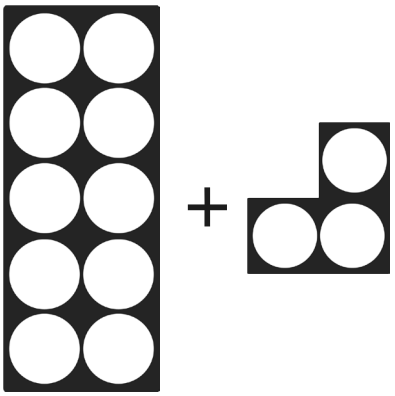

thirteen

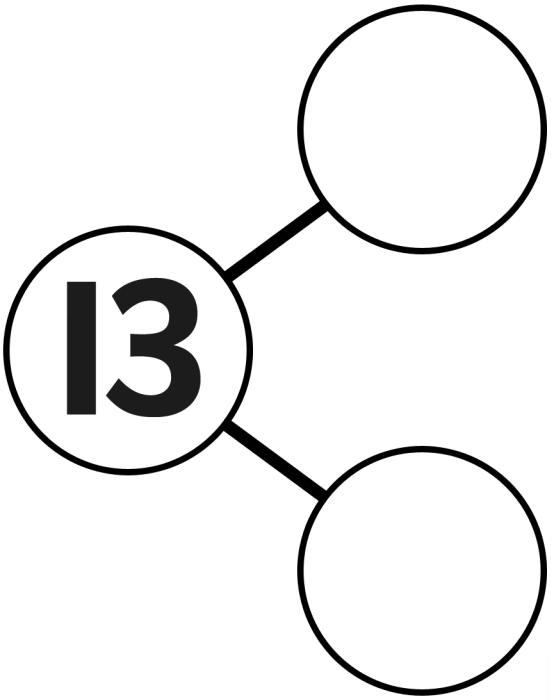

hundreds	tens	units
	1	3

14	12
one more +1	one less -1

13 13 13

thirteen

REGENT STUDIES
Focused education on life's walk!
www.regentstudies.com

14

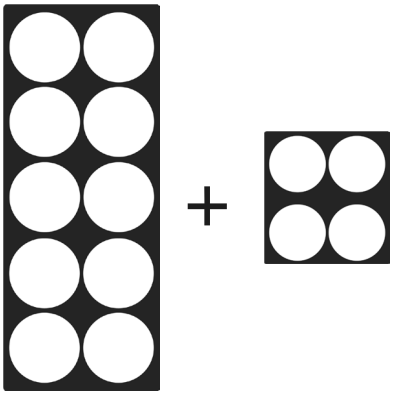

fourteen

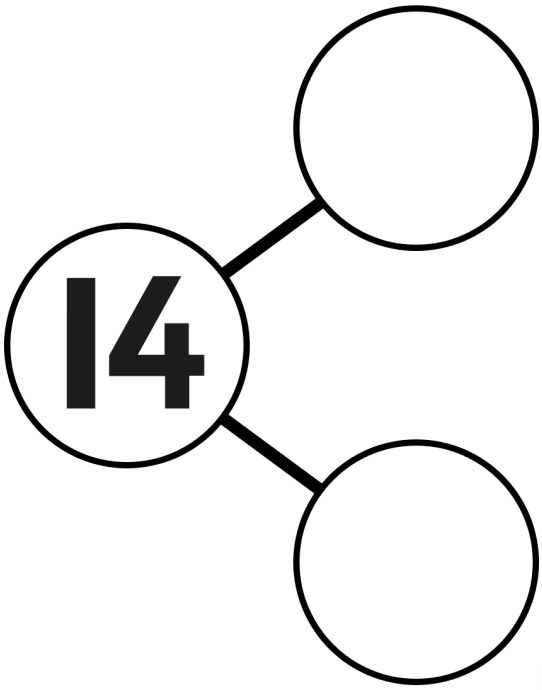

hundreds	tens	units
	1	4

15	13
one more +1	one less -1

14 14 14

fourteen

REGENT STUDIES
Focused education on life's walk!
www.regentstudies.com

15

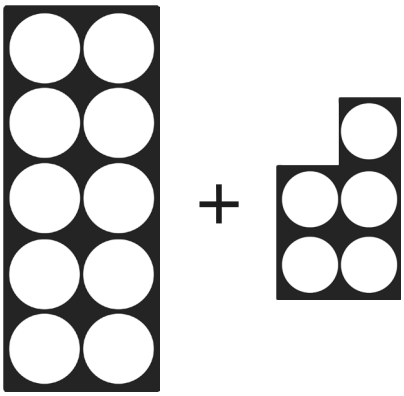

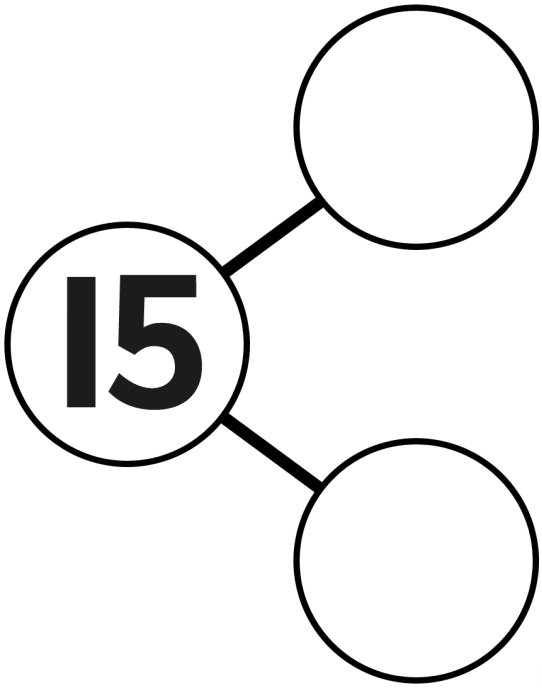

fifteen

hundreds	tens	units
	1	5

16	14
one more +1	one less -1

15 15 15

fifteen

16

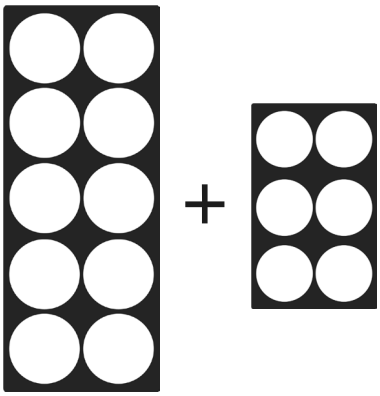

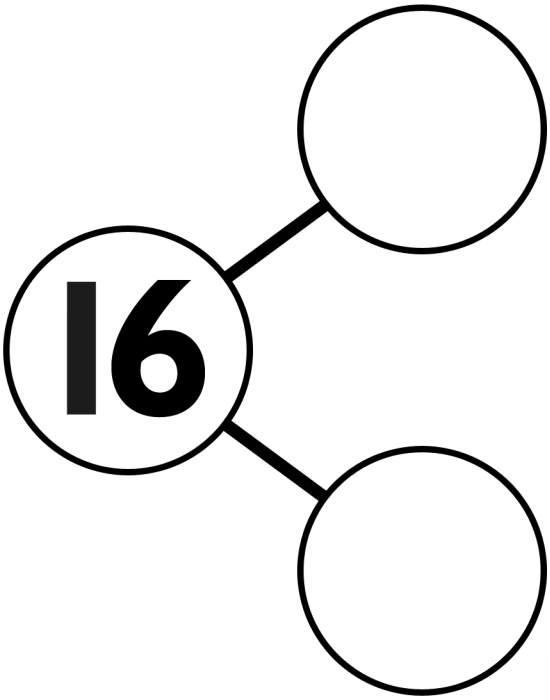

sixteen

hundreds	tens	units
	1	6

17	15
one more +1	one less -1

16 16 16

sixteen

17

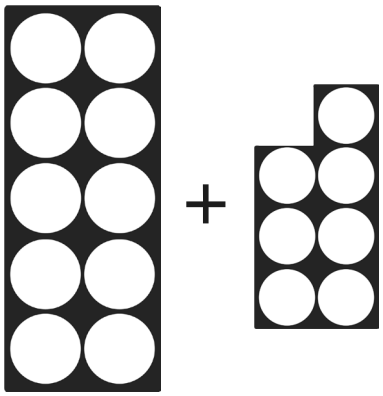

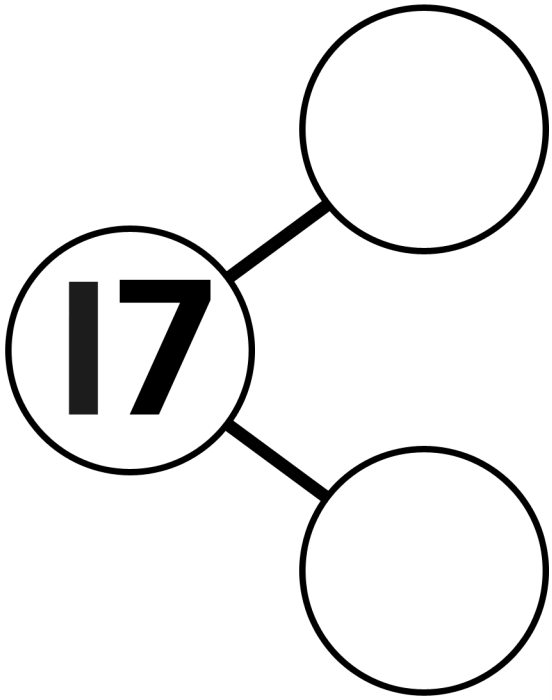

seventeen

hundreds	tens	units
	1	7

18	16
one more +1	one less -1

17 17 17

seventeen

18

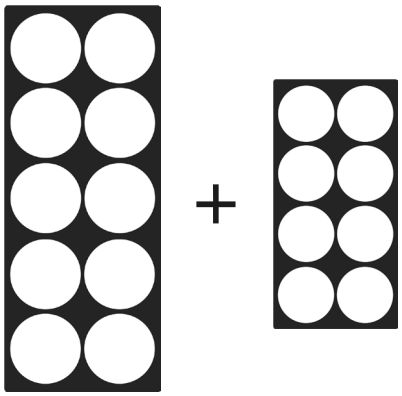

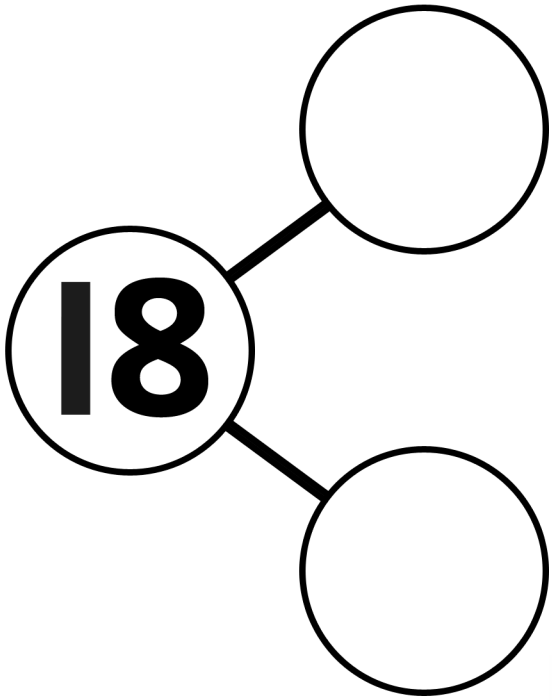

eighteen

hundreds	tens	units
	1	8

19	17
one more +1	one less -1

18 18 18

eighteen

REGENT STUDIES
Focused education on life's walk!
www.regentstudies.com

19

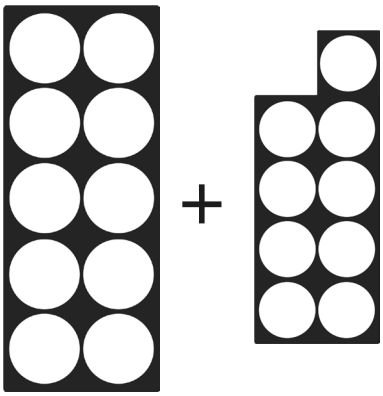

nineteen

hundreds	tens	units
	1	9

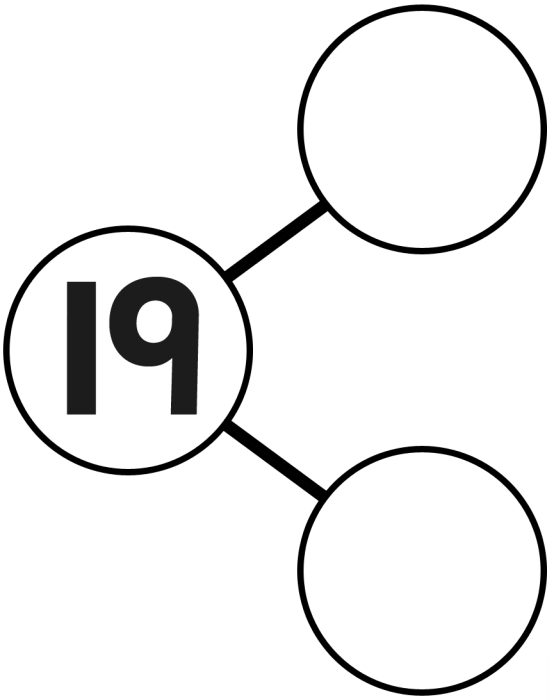

20	18
one more +1	one less -1

19 19 19

nineteen

REGENT STUDIES
Focused education on life's walk!
www.regentstudies.com

20

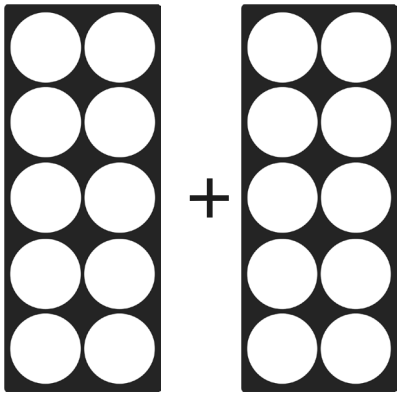

twenty

hundreds	tens	units
	2	0

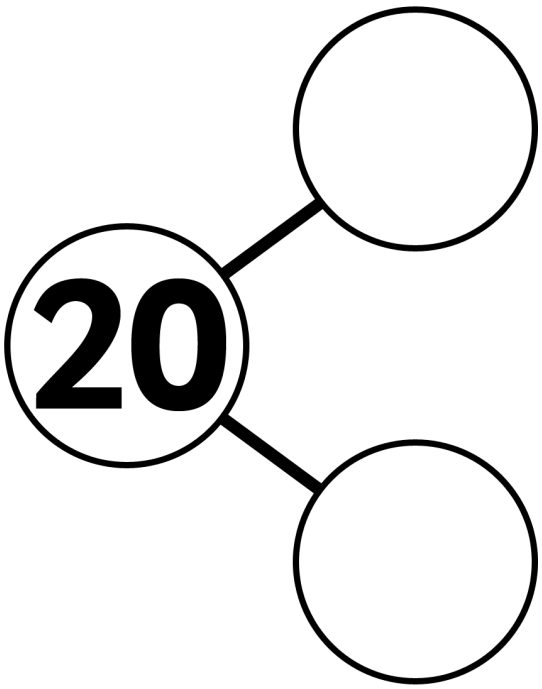

21	19
one more +1	one less -1

20 20 20

twenty

Counting in 2s Addition Worksheet

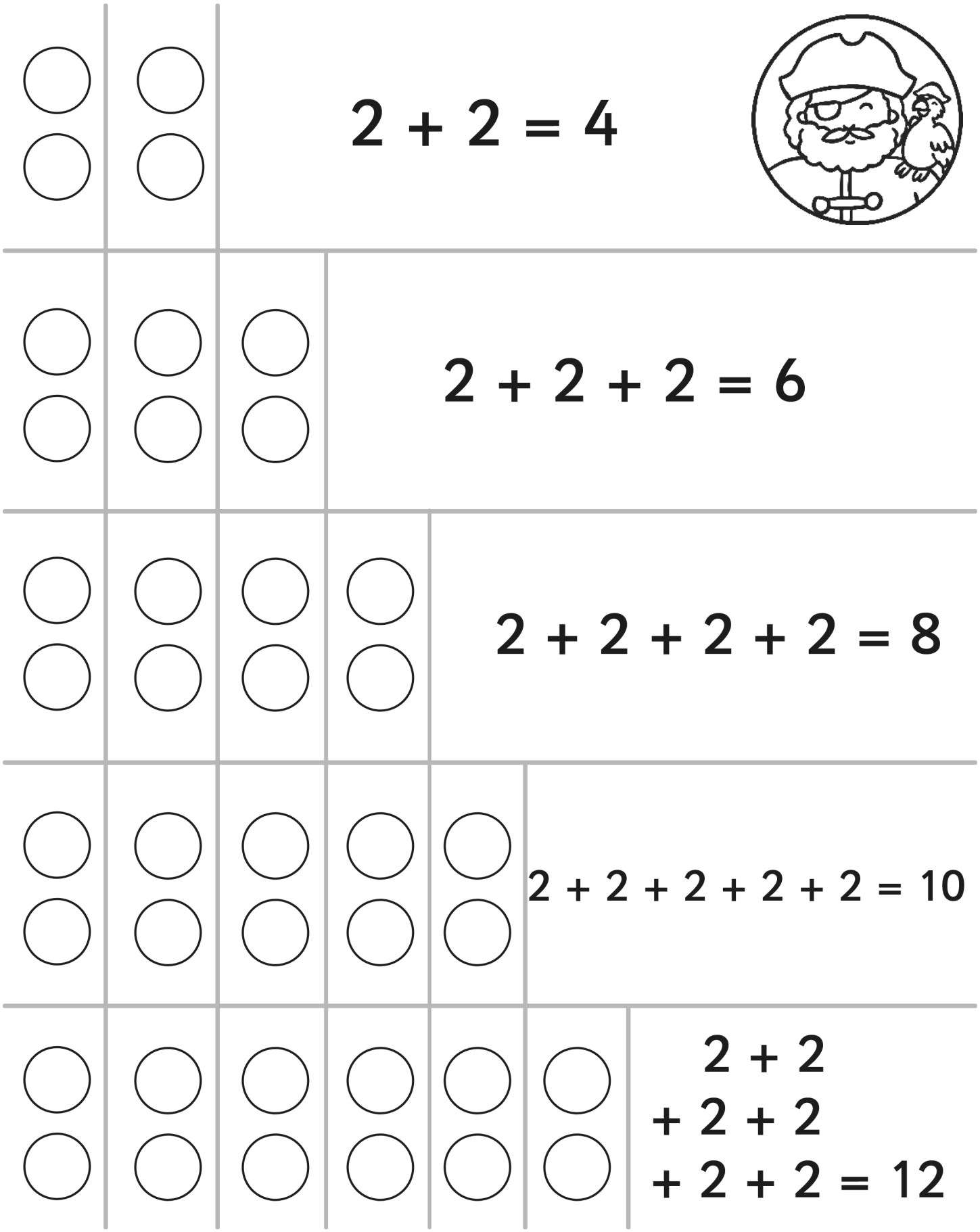

REGENT STUDIES
Focused education on life's walk!
www.regentstudies.com

Counting in 5s Addition Worksheet

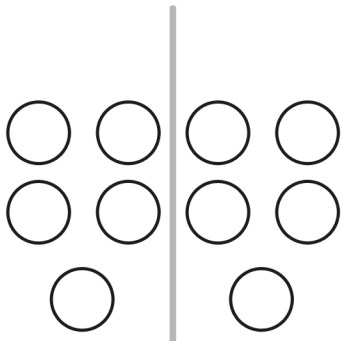

5 + 5 = 10

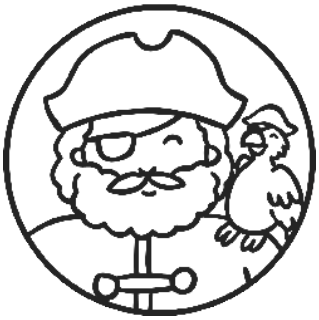

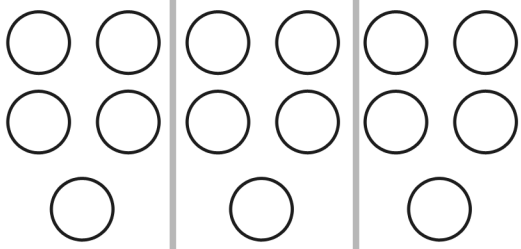

5 + 5 + 5 = 15

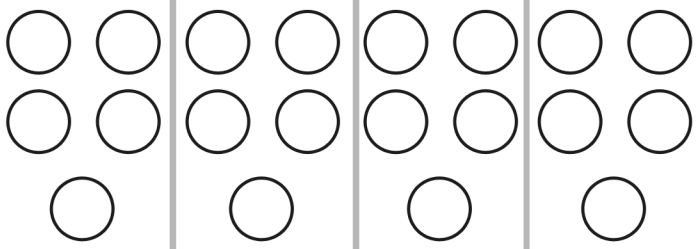

5 + 5 + 5 + 5 = 20

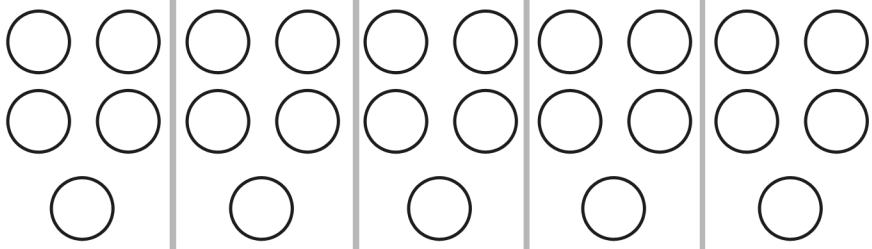

5 + 5 + 5 + 5 + 5 = 25

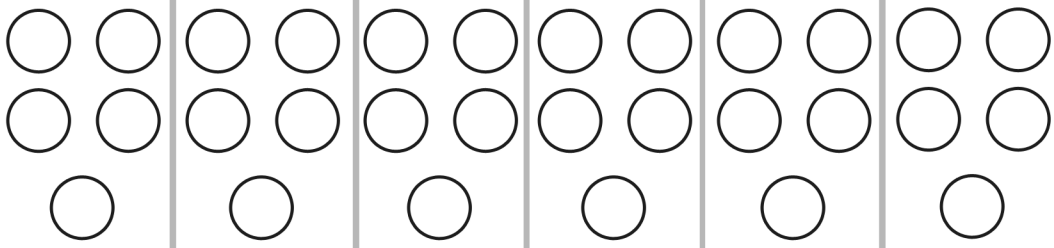

5 + 5
+ 5 + 5
+ 5 + 5 = 30

REGENT STUDIES
Focused education on life's walk!
www.regentstudies.com

Counting in 10s Addition Worksheet

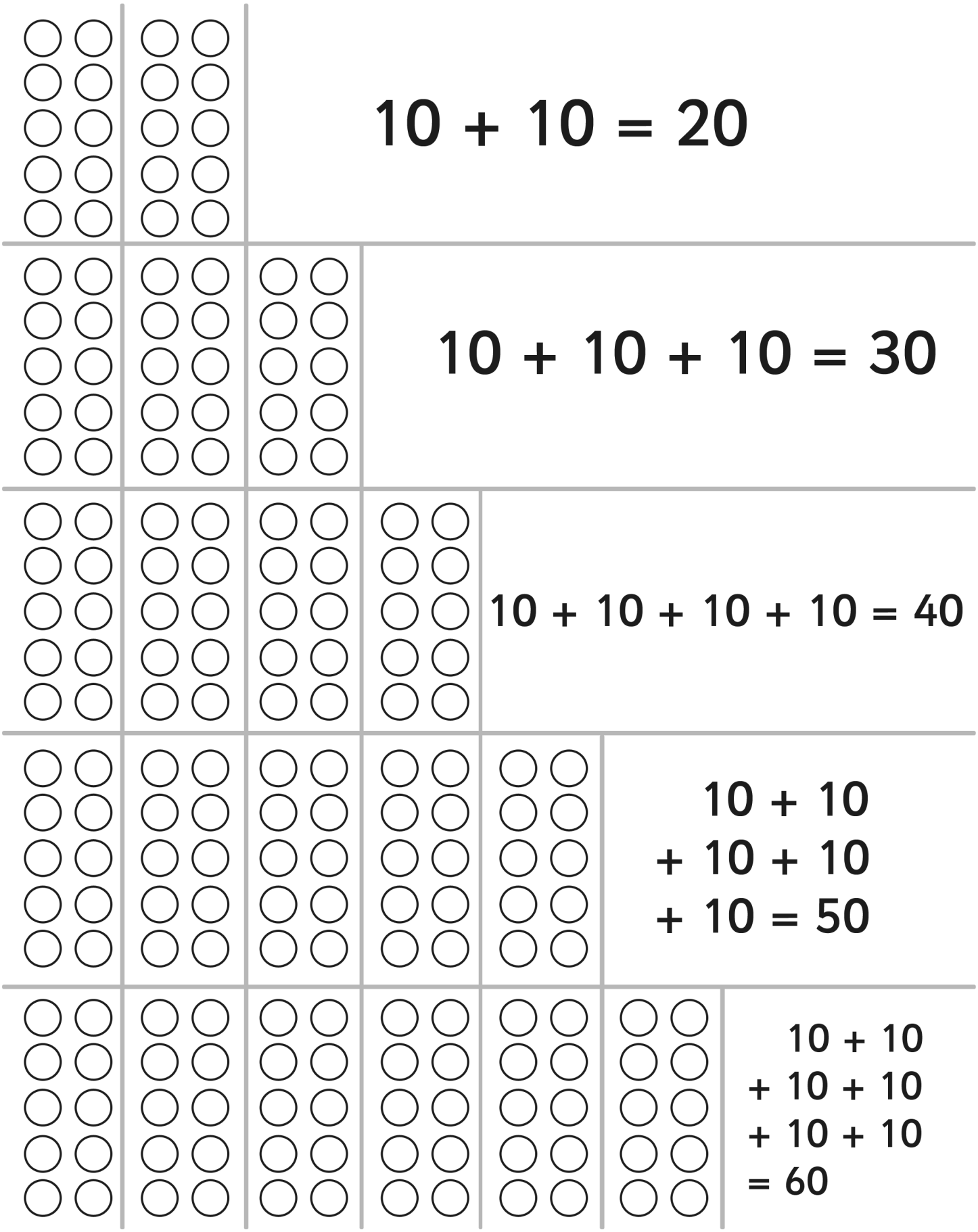

REGENT STUDIES
Focused education on life's walk!
www.regentstudies.com

One More, One Less Number Writing Sheet

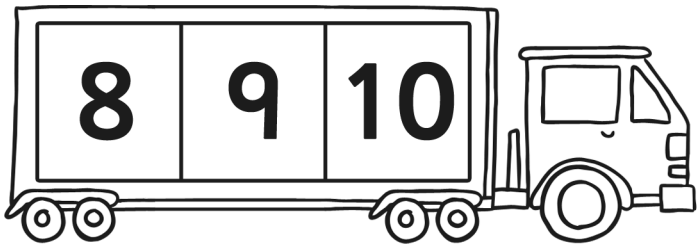

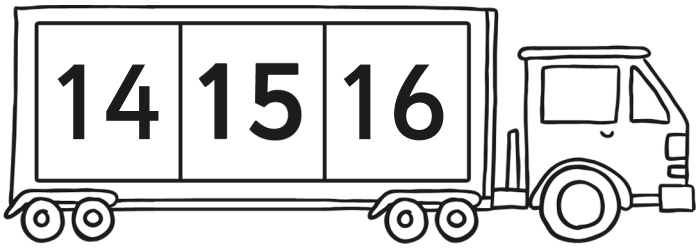

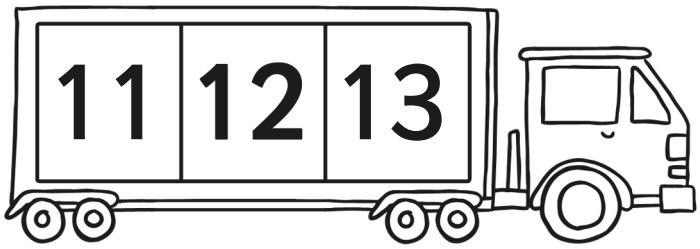

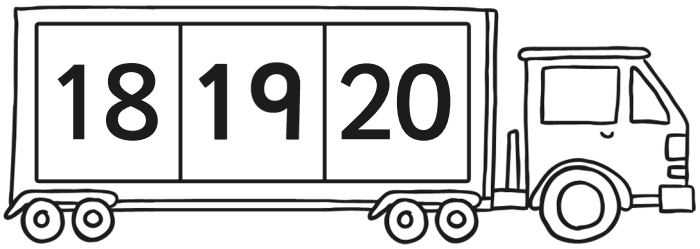

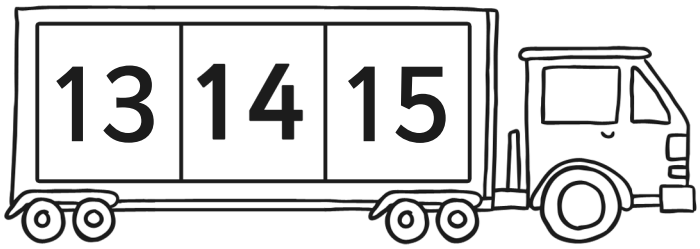

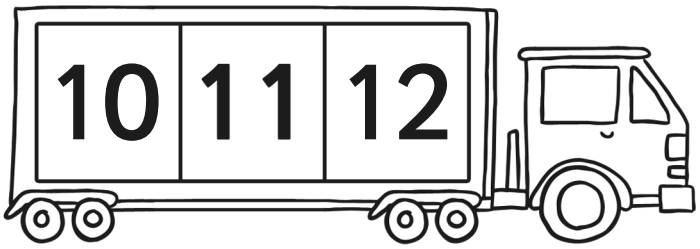

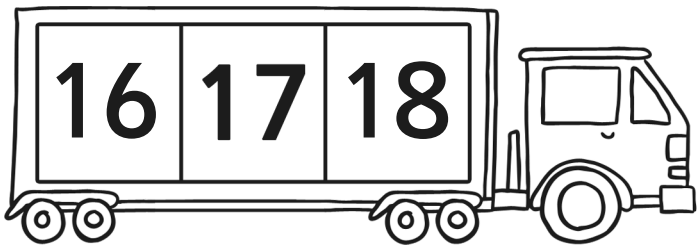

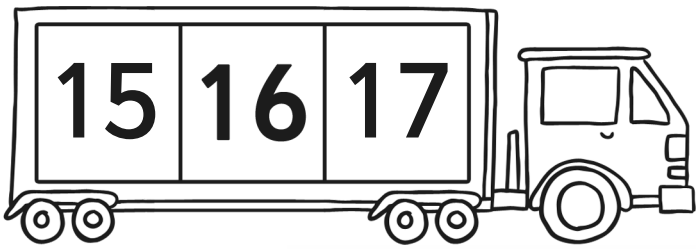

Write the numbers that come before and after.

Counting to and across 100 from Any Given Number Forwards and Backwards

1	2	3	4	5	6	7	8	9	10
11	12	13	14	15	16	17	18	19	20
21	22	23	24	25	26	27	28	29	30
31	32	33	34	35	36	37	38	39	40
41	42	43	44	45	46	47	48	49	50
51	52	53	54	55	56	57	58	59	60
61	62	63	64	65	66	67	68	69	70
71	72	73	74	75	76	77	78	79	80
81	82	83	84	85	86	87	88	89	90
91	92	93	94	95	96	97	98	99	100

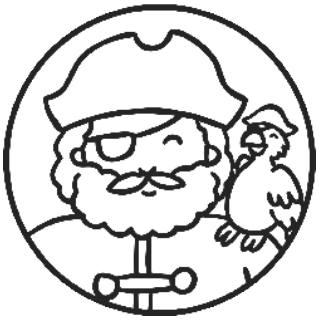

Can you complete the following sequences by counting on or counting back in 1s? Use the hundred square to help if you need to.

Forward:

1. 1, 2, 3, 4, 5, 6 , 7 , 8 , 9 , 10 ,
2. 11, 12, 13, 14, 15, 16 , 17 , 18 , 19 , 20 ,
3. 23, 24, 25, 26, 27, 28 , 29 , 30 , 31 , 32 ,
4. 41, 42, 43, 44, 45, 46 , 47 , 48 , 49 , 50 ,
5. 77, 78, 79, 80, 81, 82 , 83 , 84 , 85 , 86 ,
6. 92, 93, 94, 95, 96, 97 , 98 , 99 ,100 ,101 ,

Backwards:

1. 10, 9, 8, 7, 6, 5 , 4 , 3 , 2 , 1 ,
2. 17, 16, 15, 14, 13, 12 , 11 , 10 , 9 , 8 ,
3. 27, 26, 25, 24, 23, 22 , 21 , 20 , 19 , 18 ,
4. 39, 38, 37, 36, 35, 34 , 33 , 32 , 31 , 30 ,
5. 86, 85, 84, 83, 82, 81 , 80 , 79 , 78 , 77 ,
6. 107, 106, 105, 104, 103,102 ,101 ,100 , 99 , 98 ,

Challenge: Close your eyes and point your finger down on the hundred square. If you picked an even number count forwards. If you picked an odd number count backwards. See how far you can get in ten seconds!

Filling in Missing Numbers on a Number Line

The number lines below are not quite complete. See if you can use a hundred square or your knowledge of the number system and fill in the missing numbers.

1.	1	2	3	4	5	6	7	8	9	10
2.	91	92	93	94	95	96	97	98	99	100
3.	21	22	23	24	25	26	27	28	29	30
4.	71	72	73	74	75	76	77	78	79	80
5.	41	42	43	44	45	46	47	48	49	50
6.	31	32	33	34	35	36	37	38	39	40
7.	61	62	63	64	65	66	67	68	69	70
8.	11	12	13	14	15	16	17	18	19	20
9.	81	82	83	84	85	86	87	88	89	90
10.	51	52	53	54	55	56	57	58	59	60

Challenge – Can you create a number line for the next set of numbers after 100?

101	102	103	104	105	106	107	108	109	110

Using Mathematical Language – More than or Less Than

Using words in maths is almost as important as using numbers. To complete this sheet you will need to use the words below. Copy them out underneath and then talk to an adult about what they mean.

More Than	*Less than (fewer)*	*Equal to*	*Most*	*Least*
More Than	Less than (fewer)	Equal to	Most	Least

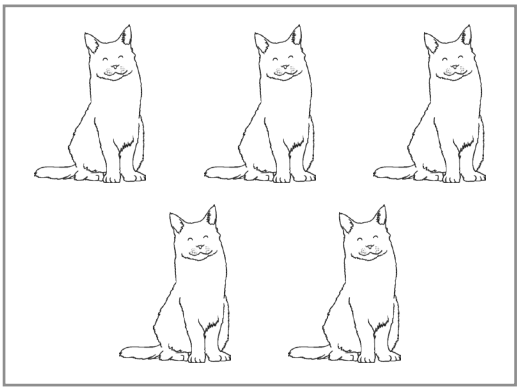

Here are five cats. For each other group of objects below, can you say if the number of animals in the box is fewer than 5, more than 5 or equal to 5. Write the correct answer below the box.

When you have finished, decide which box has most animals in it and write MOST in the box. Next decide which box has LEAST animals in it and write LEAST in the box.

Challenge – draw some sets of animals more than and fewer than 7.

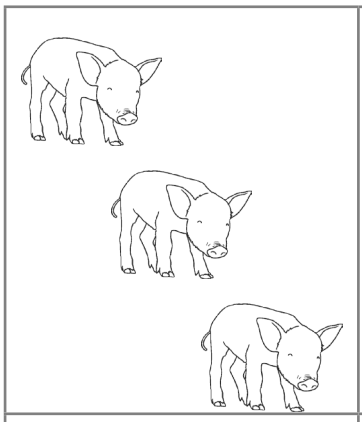	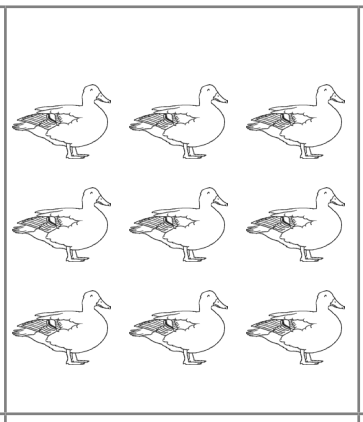	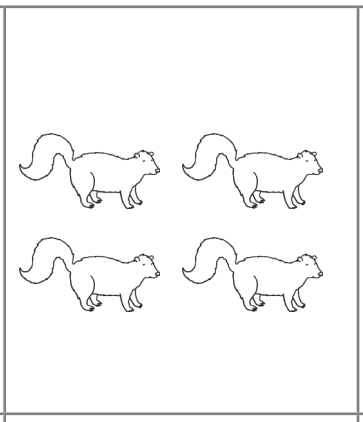	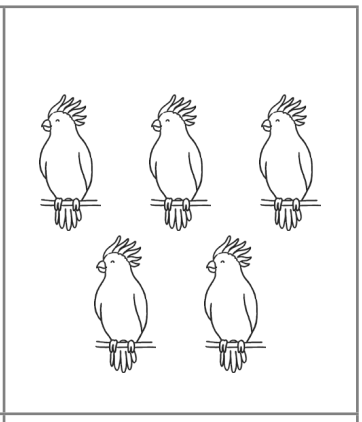
e.g. Less than 5	Most	Less than 5	Equal to 5
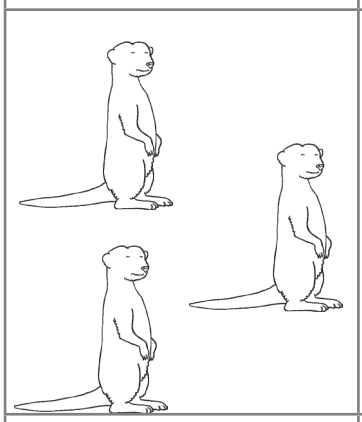	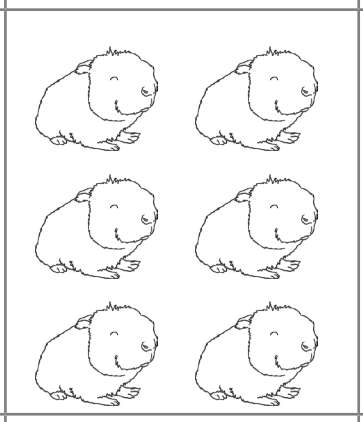	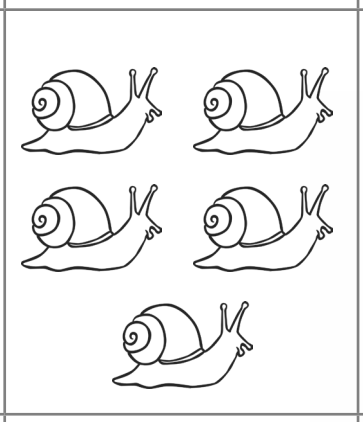	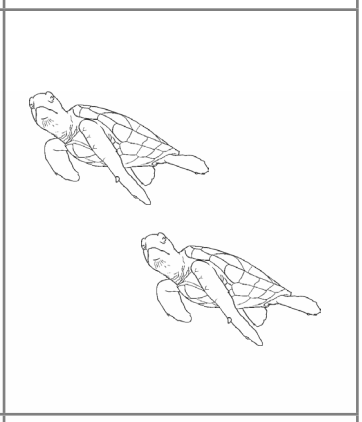
Less than 5	More than 5	Equal to 5	Least